Additional Practice on Challenge 1-4

#5

Bisect the given segments.

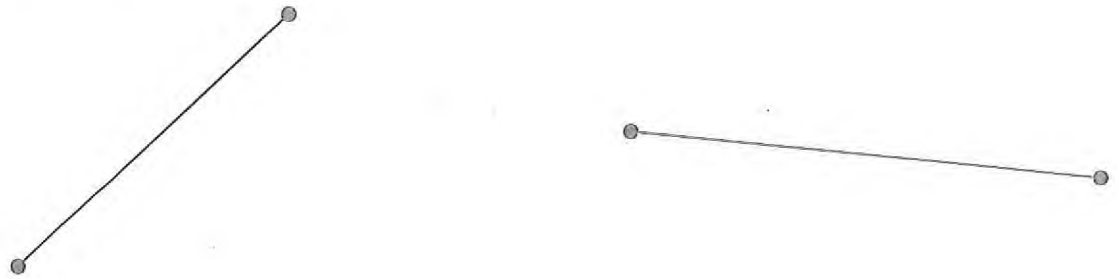

Bisect the given angles.

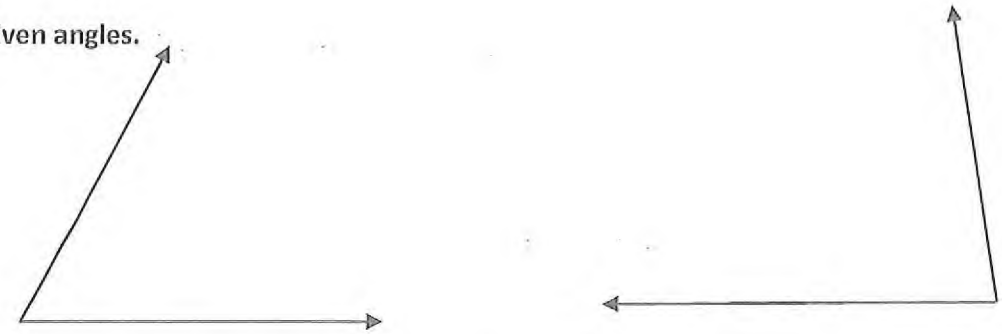

Copy the given segments.

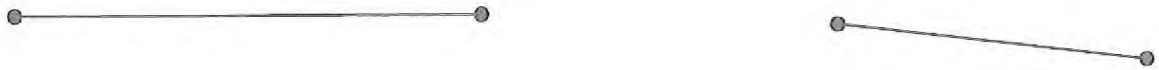

Copy the given angles.

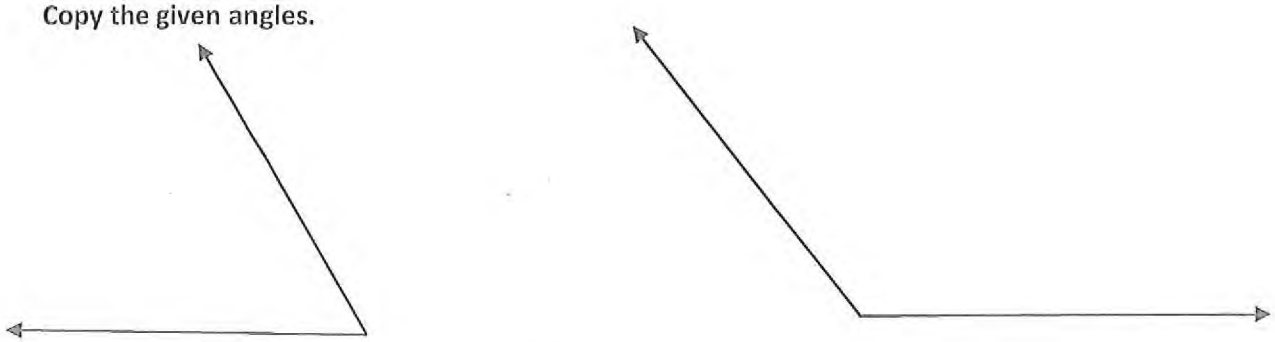